Math online school

Which number is missing here?

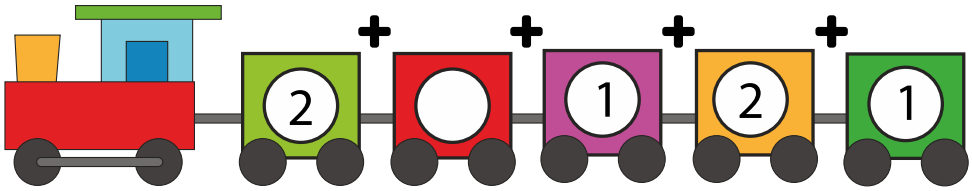

= 7

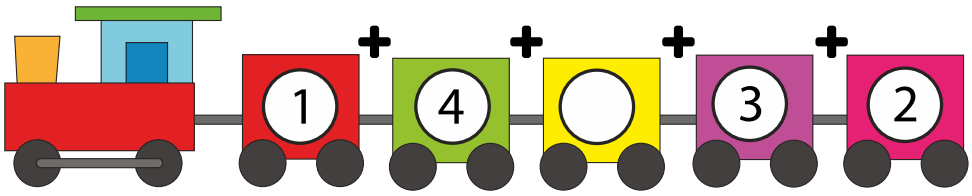

= 15

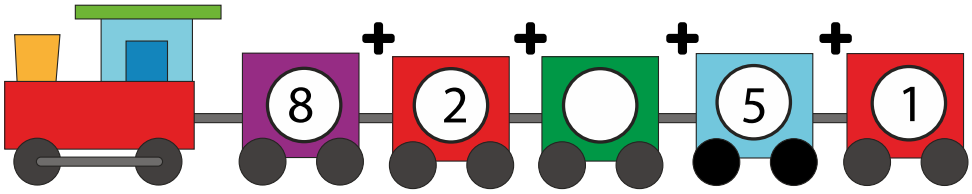

= 20

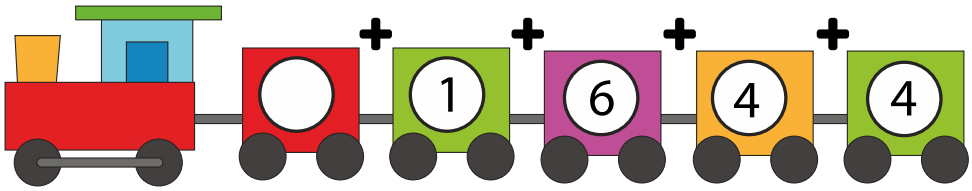

= 18

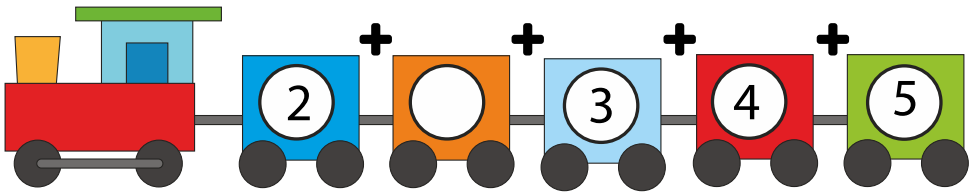

= 16